6.1 Solving Systems of Equations by Graphing

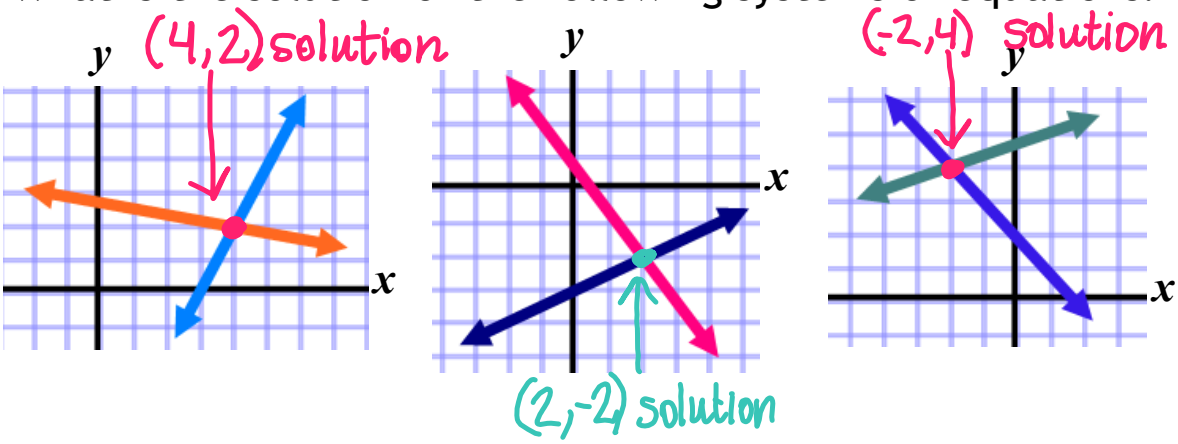

What is the solution of the following systems of equations?

The three above examples are called consistent independent systems because the lines are distinct (meaning independent) and intersect (meaning consistent).

Decide whether the ordered pair is a solution of the system of linear equations.

1. $-x + y = -2$
   $2x + y = 10$

$(-4, -2)$ not a solution
x y

$\cancel{+}-4 + -2 \stackrel{?}{=} -2$

$2 \neq -2$

Decide whether the ordered pair is a solution of the system of linear equations.

2. $3x + y = 11$ ✓
$x - 2y = 6$

$(4, -1)$ Solution
x y

$3(4) + -1 \stackrel{?}{=} 11$
$12 + -1 = 11$
$11 = 11$ ✓

$4 - 2(-1) \stackrel{?}{=} 6$
$4 + 2 = 6$
$6 = 6$ ✓

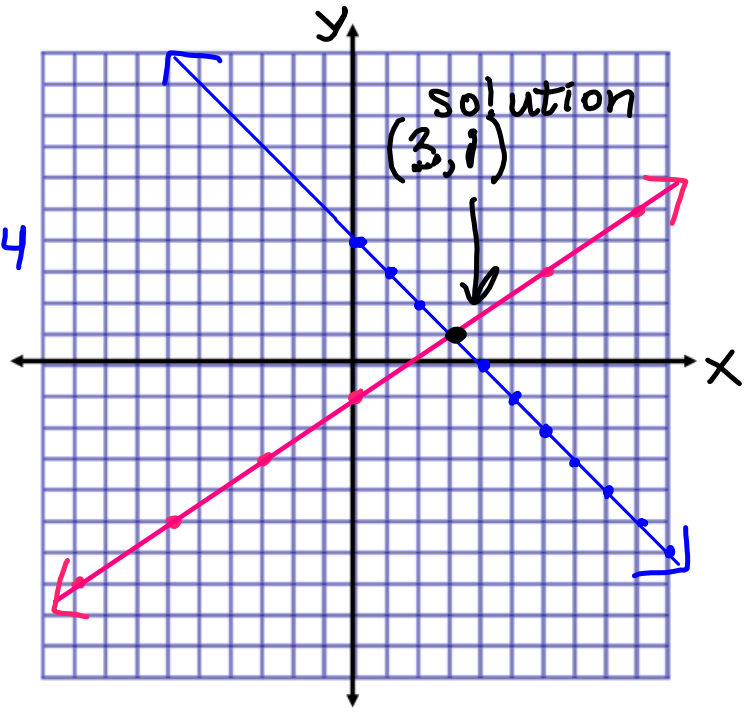

Solve the system of equations by graphing.

3. $y = \frac{2}{3}x - 1$
$y = -x + 4$

$y = \frac{2}{3}x - 1$
$m = \frac{2}{3}$
y-int $= -1$

$y = -x + 4$
$m = -\frac{1}{1}$
y-int $= 4$

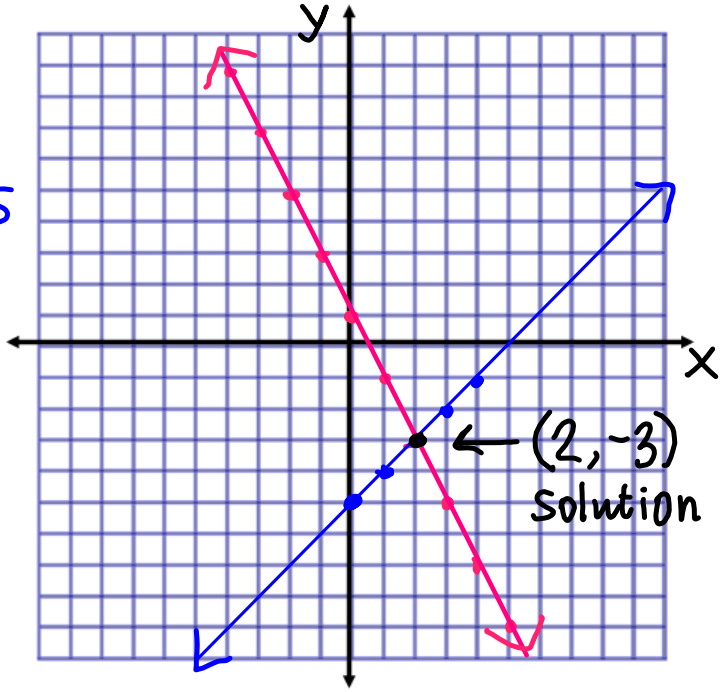

Solve the system of equations by graphing.

4. $y = -2x + 1$
   $y = x - 5$

$y=-2x+1$
$m=-2$
y-int = 1

$y=x-5$
$m=1$
y-int $=-5$

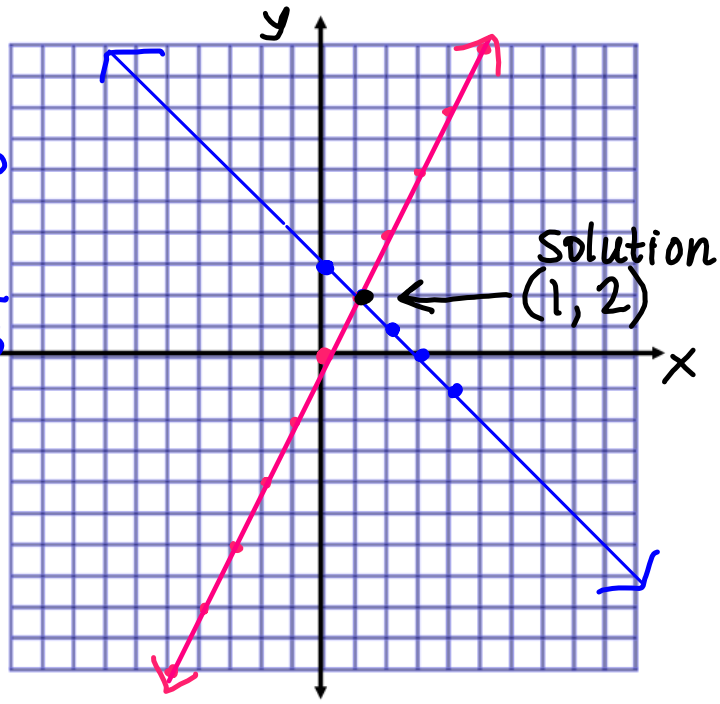

Solve the system of equations by graphing.

5. $y = 2x$
   $x + y = 3$

$y=2x+0$
$m=2$
y-int $=0$

$y=mx+b$
$\cancel{x}+\boxed{y}=3$
$\cancel{-x}\quad -x$
$y=-x+3$
$m=-1$
y-int $=3$

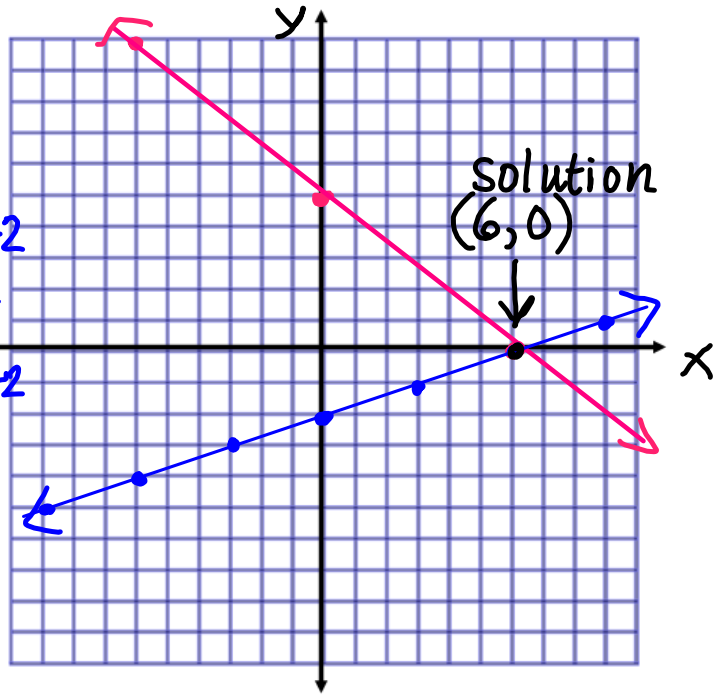

Solve the system of equations by graphing.

6. $5x + 6y = 30$

$y = \frac{1}{3}x - 2$

$y = mx + b$

$\cancel{5x} + \boxed{6y} = 30$

$-\cancel{5x} \quad -5x$

$\frac{\cancel{6}y}{\cancel{6}} = \frac{-5x}{6} + \frac{30}{6}$

$y = -\frac{5}{6}x + 5$

$m = -\frac{5}{6}$

y-int = 5

$y = \frac{1}{3}x - 2$

$m = \frac{1}{3}$

y-int = -2

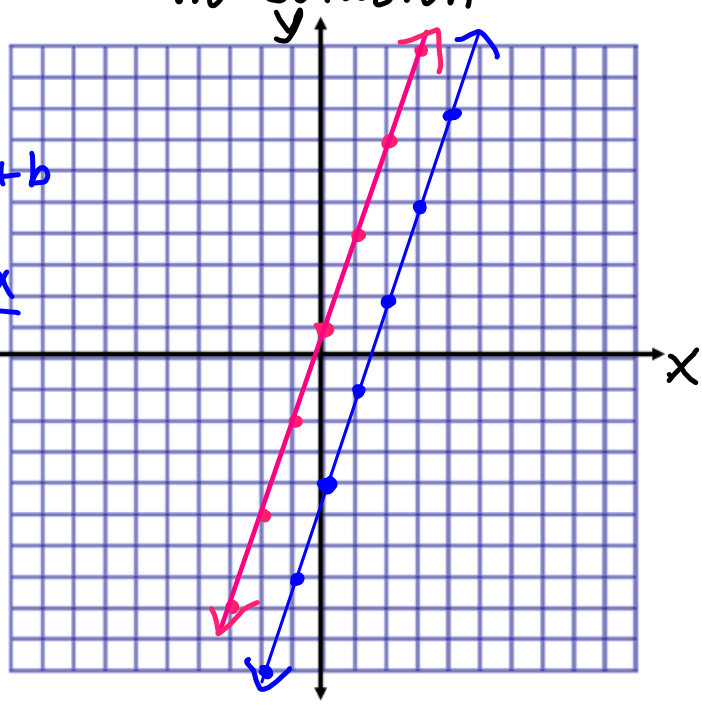

Solve the system of equations by graphing.

7. $y = 3x + 1$

$-3x + y = -4$

$y = 3x + 1$

$m = 3$

y-int = 1

$y = mx + b$

$-3x + \boxed{y} = -4$

$+3x \quad +3x$

$y = 3x - 4$

$m = \frac{3}{1}$

y-int = -4

no solution

Solve the system of equations by graphing.

8.

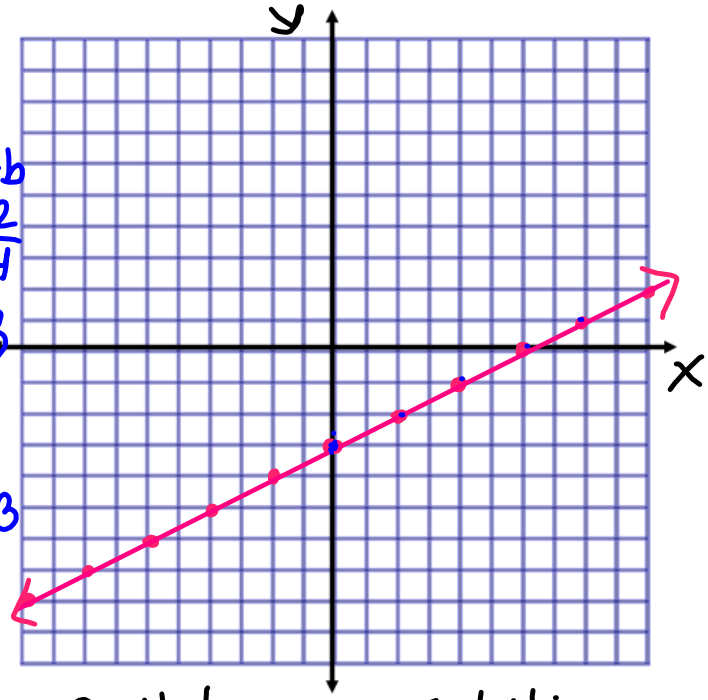

$x - 2y = 6$

$4y = 2x - 12$

$y = mx + b$

$\cancel{x} - 2\boxed{y} = 6$

$\cancel{x} \quad -x$

$\frac{-2y}{-2} = \frac{-x}{-2} + \frac{6}{-2}$

$y = \frac{1}{2}x - 3$

$m = \frac{1}{2}$

y-int = -3

$y = mx + b$

$\frac{4\boxed{y}}{4} = \frac{2x}{4} - \frac{12}{4}$

$y = \frac{1}{2}x - 3$

$m = \frac{1}{2}$

y-int = -3

infinitely many solutions

10.

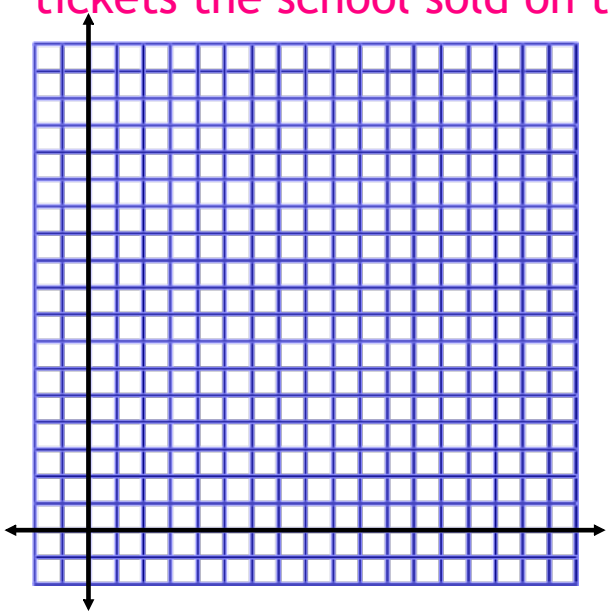

The school is selling tickets for a fundraising event. The school sold 12 tickets for $40 on the first day of the sale. Student tickets cost $2 each and non-student tickets cost $4 each. Find the number of student tickets and the number of non-student tickets the school sold on the first day.